Year 3

Multiplication and Division

Name _____

1

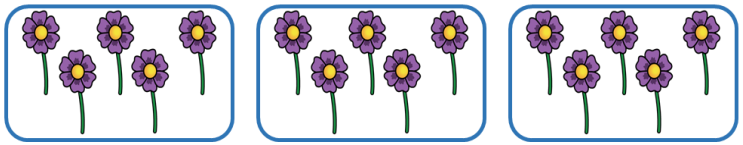

Complete the sentences.

There are ____ equal groups of ____ flowers.

There are ____ flowers in total.

2 marks

2

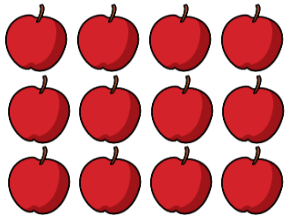

Complete the number sentences for the array.

____ + ____ + ____ = ____

____ × ____ = ____

2 marks

3 Five people have 8 grapes each.
How many grapes do they have altogether?

_____ grapes

1 mark

4 Complete the bar model.

35				

1 mark

5 Teddy has 32 cars to tidy away.
He puts 8 cars in each box.
How many boxes are needed?

_____ boxes

1 mark

6 Tick all the statements that are equal to 8×2

2×8	
$7 \times 2 + 2$	
4×4	
$7 \times 2 + 8$	

2 marks

7

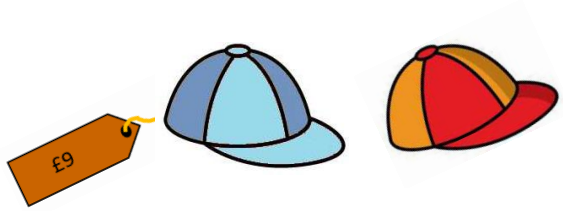

A blue hat costs £9

A red hat costs 4 times as much.

How much do the blue hat and red hat cost **altogether**?

.

£ _____

8 Fill in the boxes.

Use a **different** number in each box.

$$24 \div \square = \square$$

$$\square = 24 \div \square$$

2 marks

9 Complete the missing number.

$$\square \times 4 = 32 \div 4$$

1 mark

10 I am dividing a 2-digit number by 3

My answer is a whole number.

What could my missing digit be?

$$1\square \div 3$$

List all the possible answers.

_____

1 mark

Circle how confident you feel with multiplication & division.

1	2	3	4	5
Not confident				Very confident

2 marks